## Count the shape, Counting

### Class III, Mathematics

Q1.

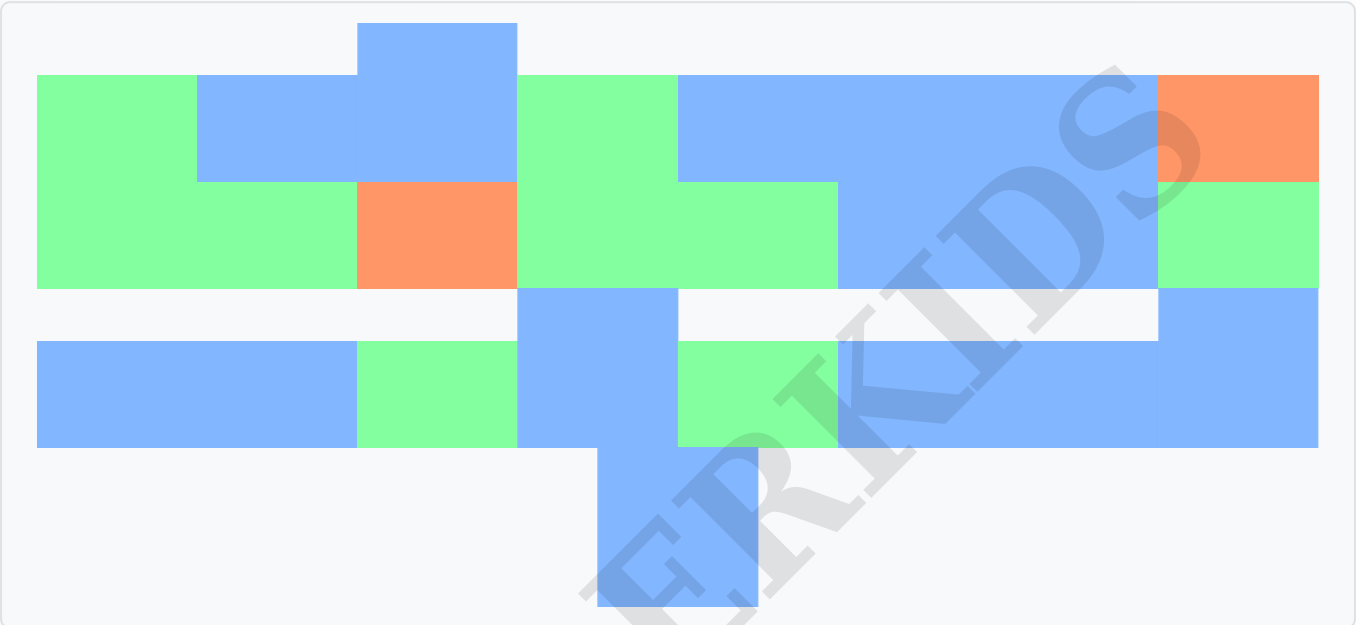

How many squares are there in the given image?

A. 4
B. 2
C. 10
D. 9

Q2. How many triangles are there in the given image?

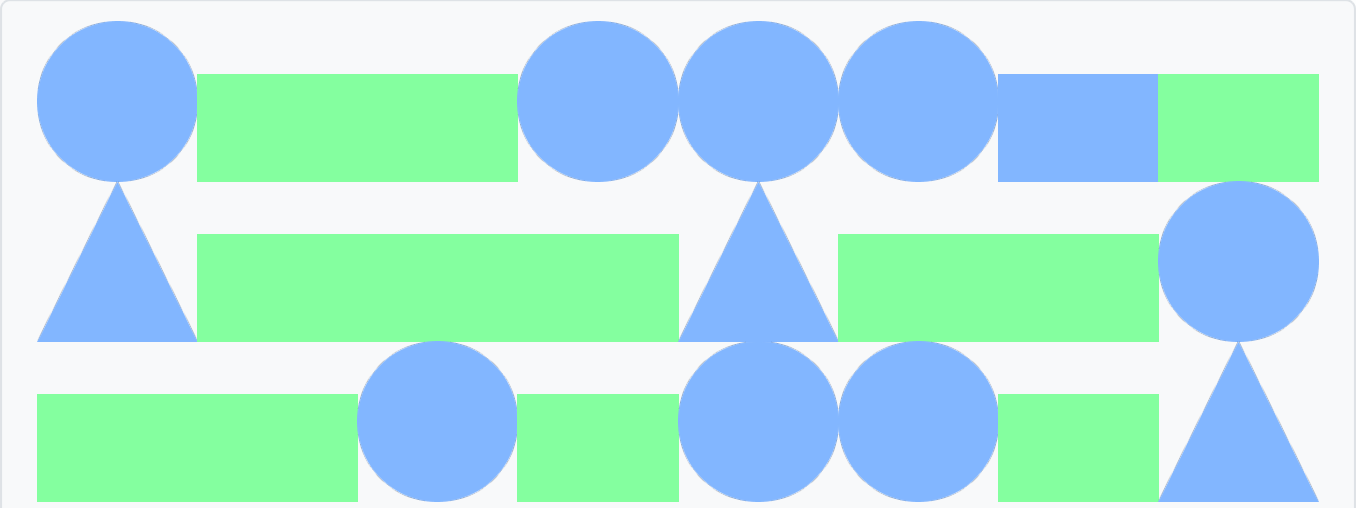

WONDERKIDS

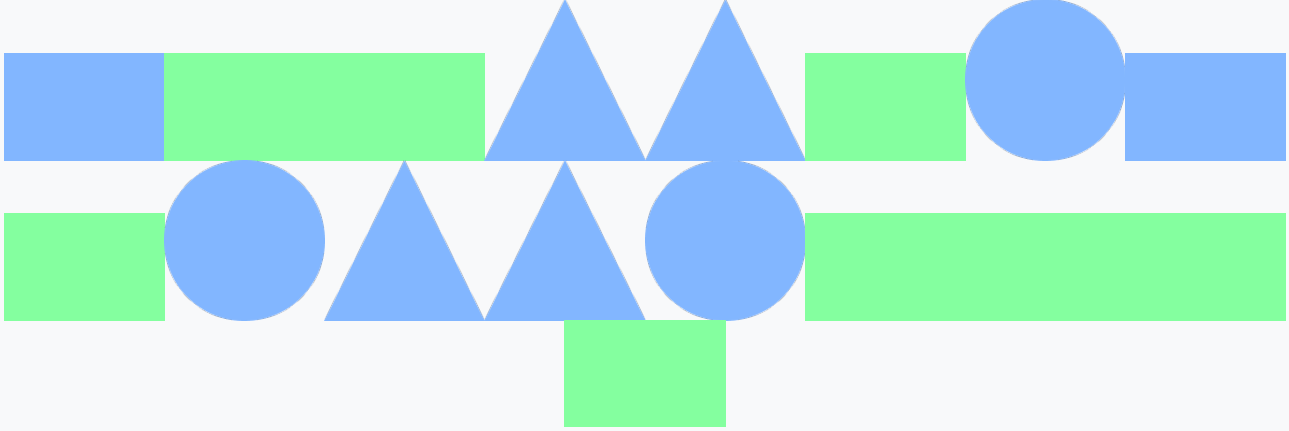

A. 7
B. 11
C. 20
D. 3

## Q3. How many triangles are there in the given image?

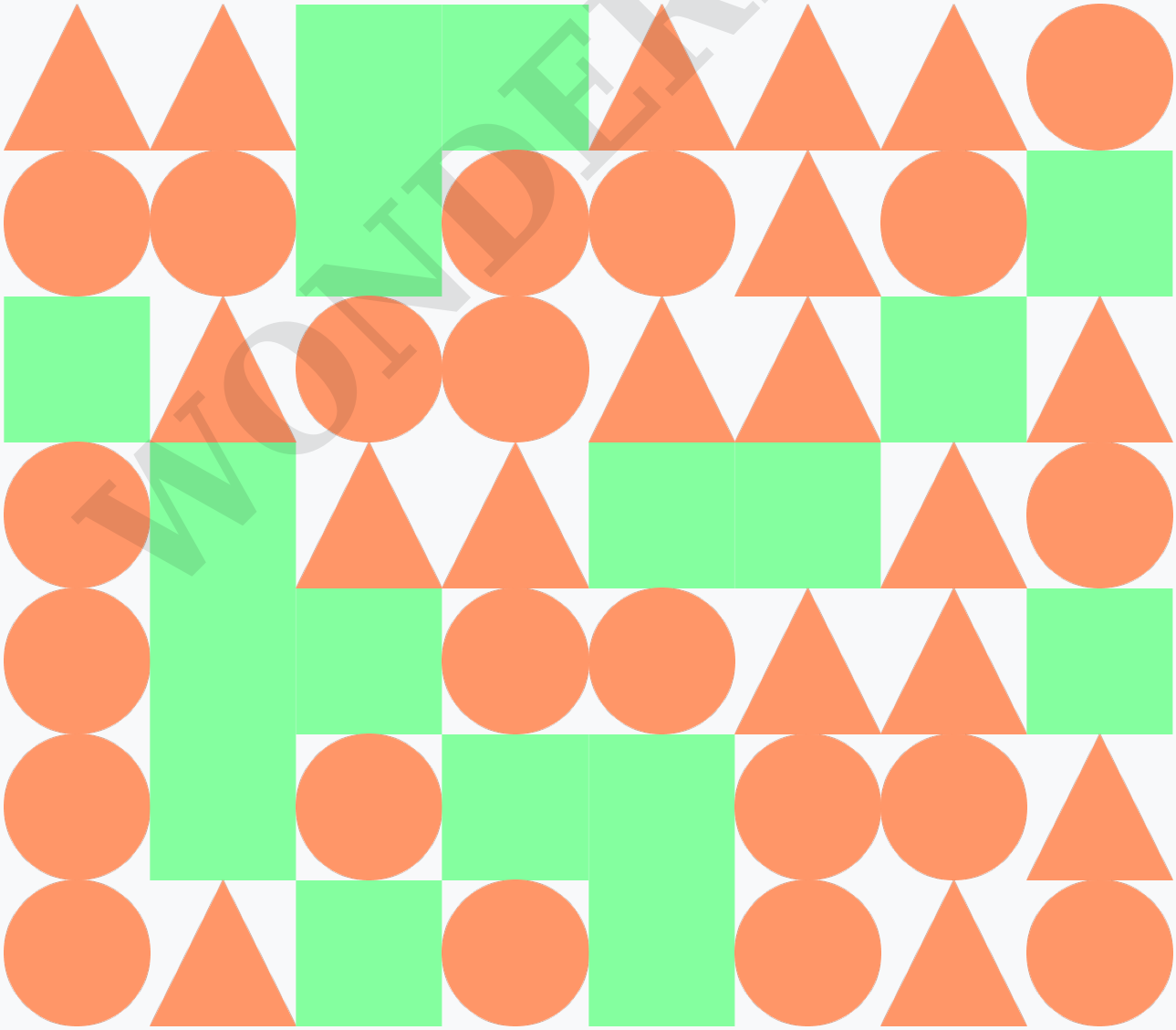

WONDERKIDS

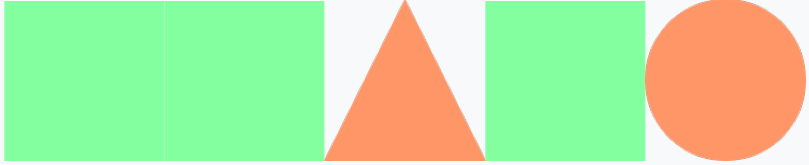

A. 19
B. 7
C. 20
D. 15

## Q4.

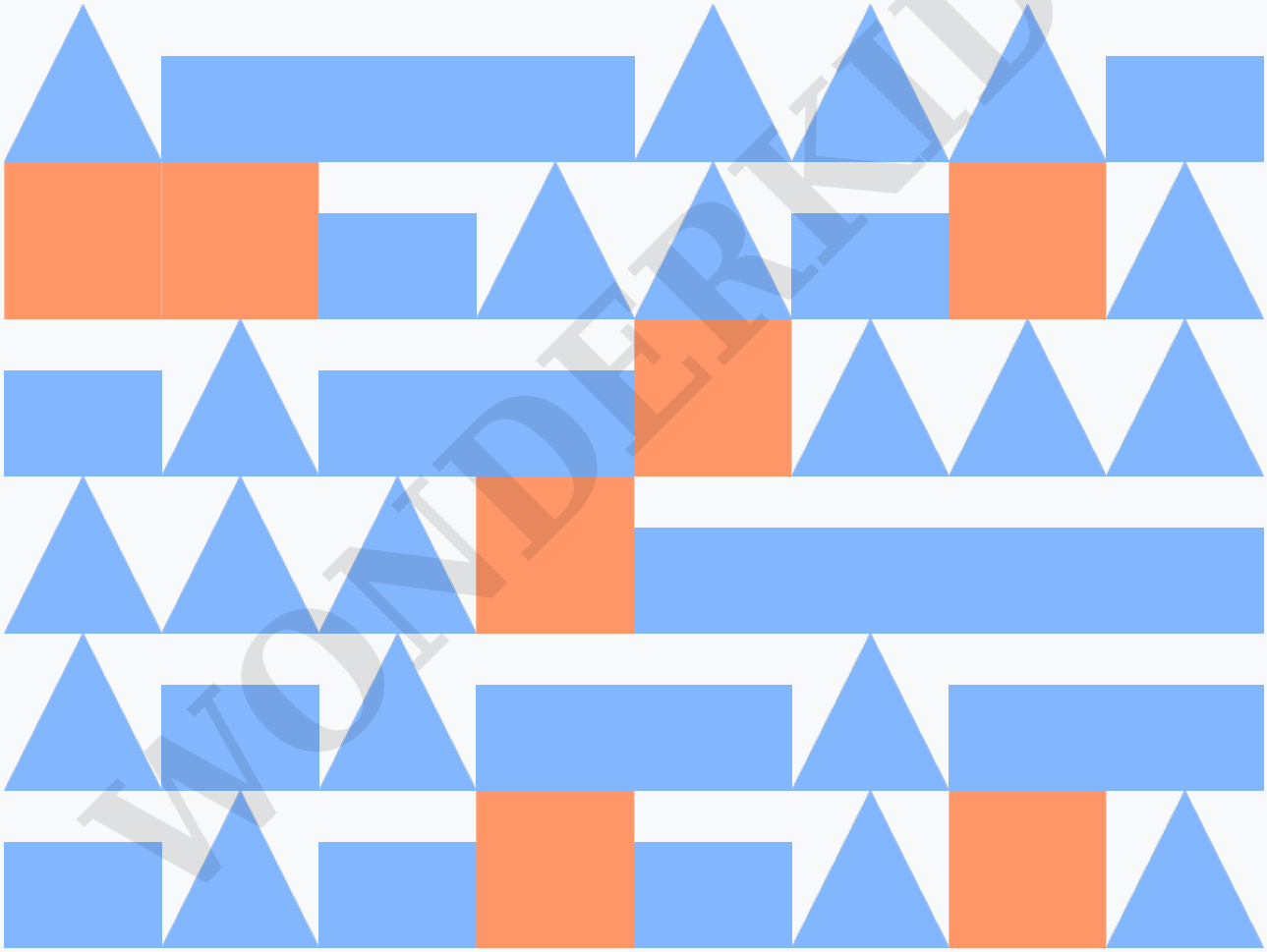

How many triangles are there in the given image?

A. 5
B. 7
C. 20
D. 16

## Q5.

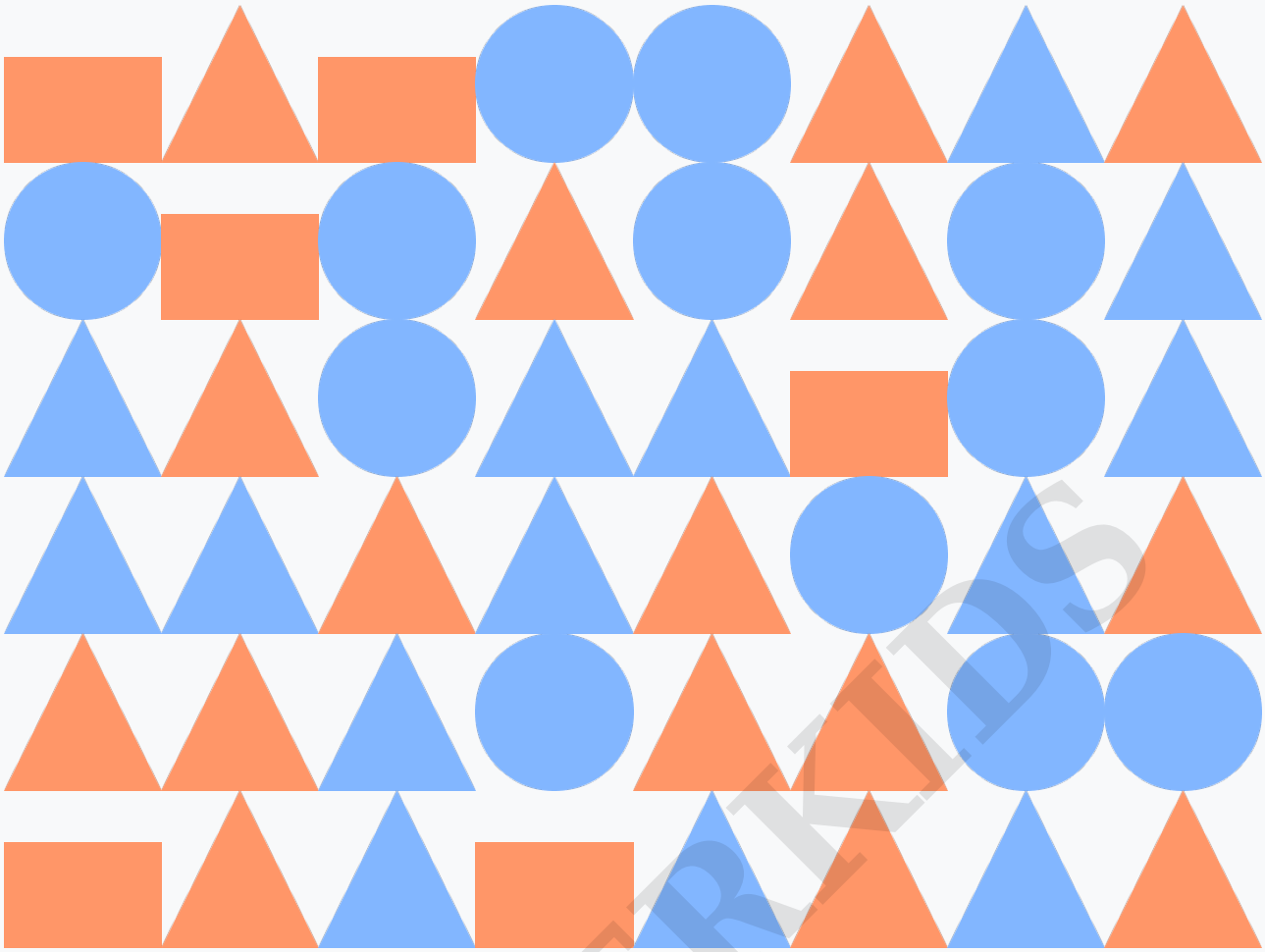

How many circles are there in the given image?

WONDERKIDS

A. 16
B. 12
C. 14
D. 6

WONDERKIDS

Q6.

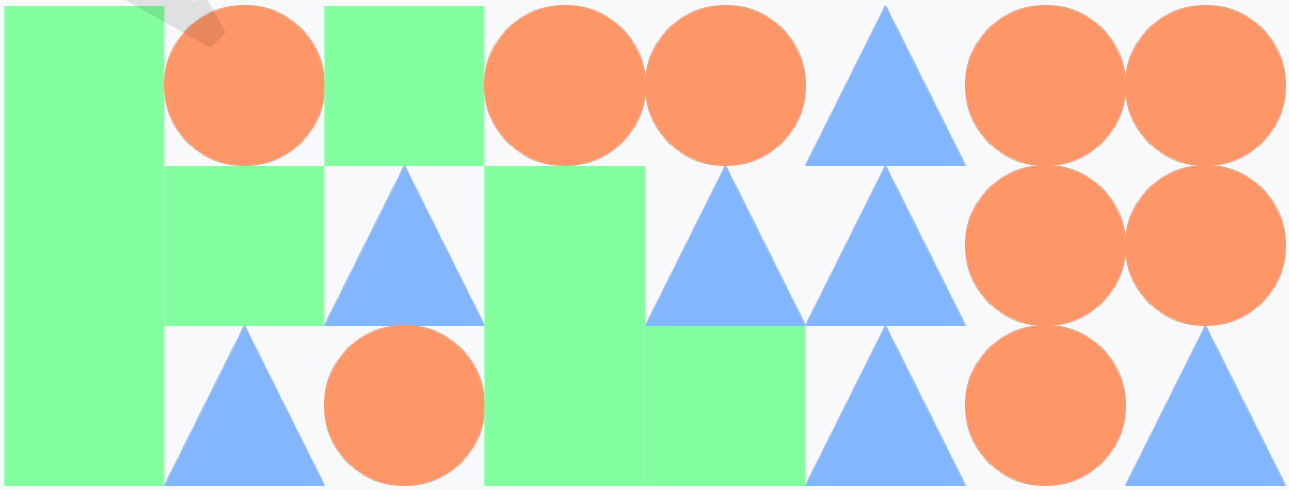

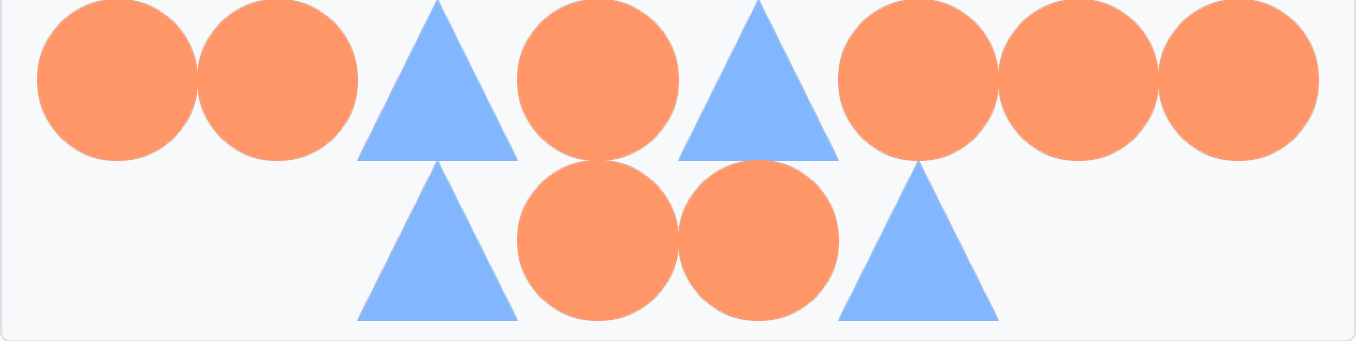

How many triangles are there in the given image?

A. 8
B. 11
C. 5
D. 12

## Q7.

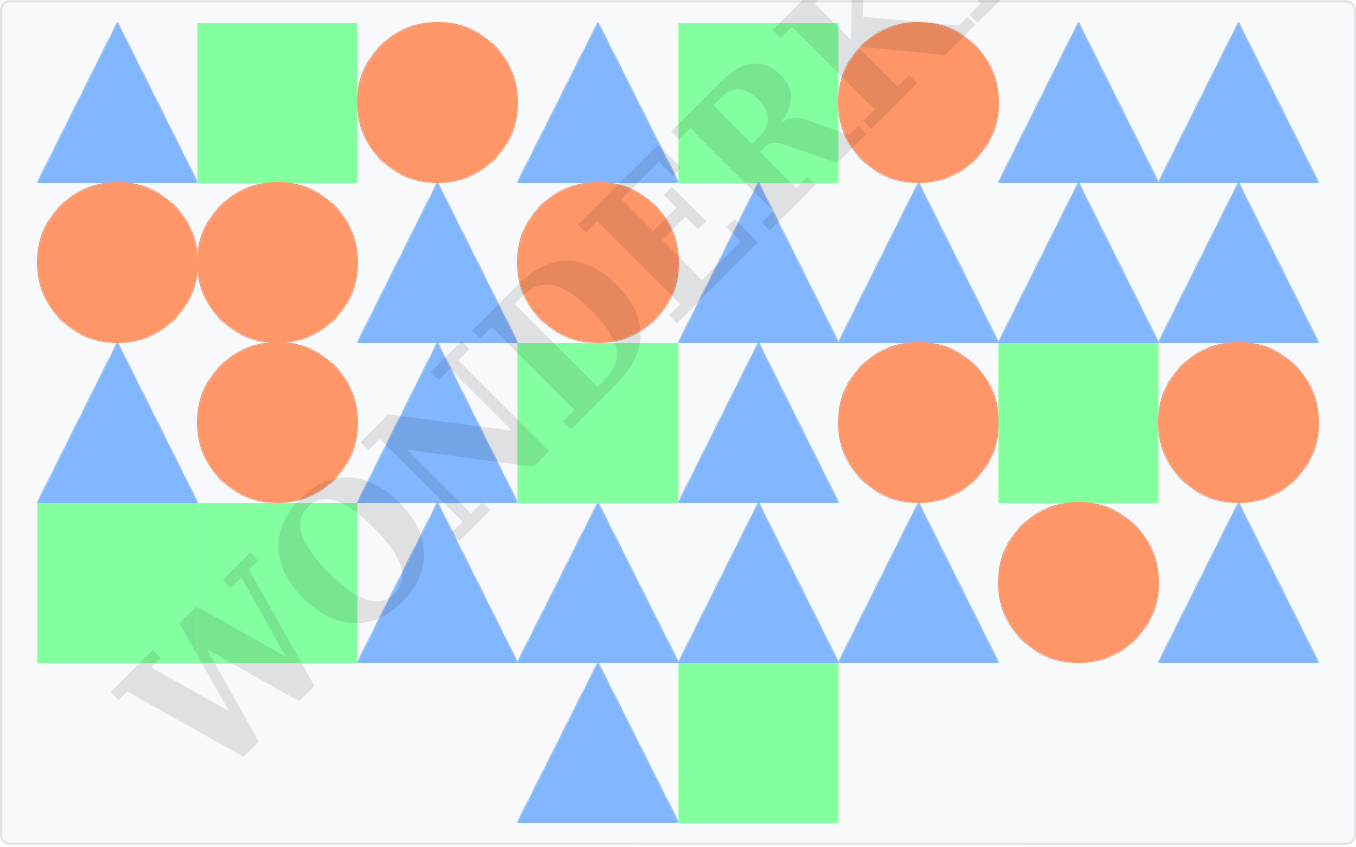

How many circles are there in the given image?

A. 6
B. 9
C. 1
D. 18

## Q8.

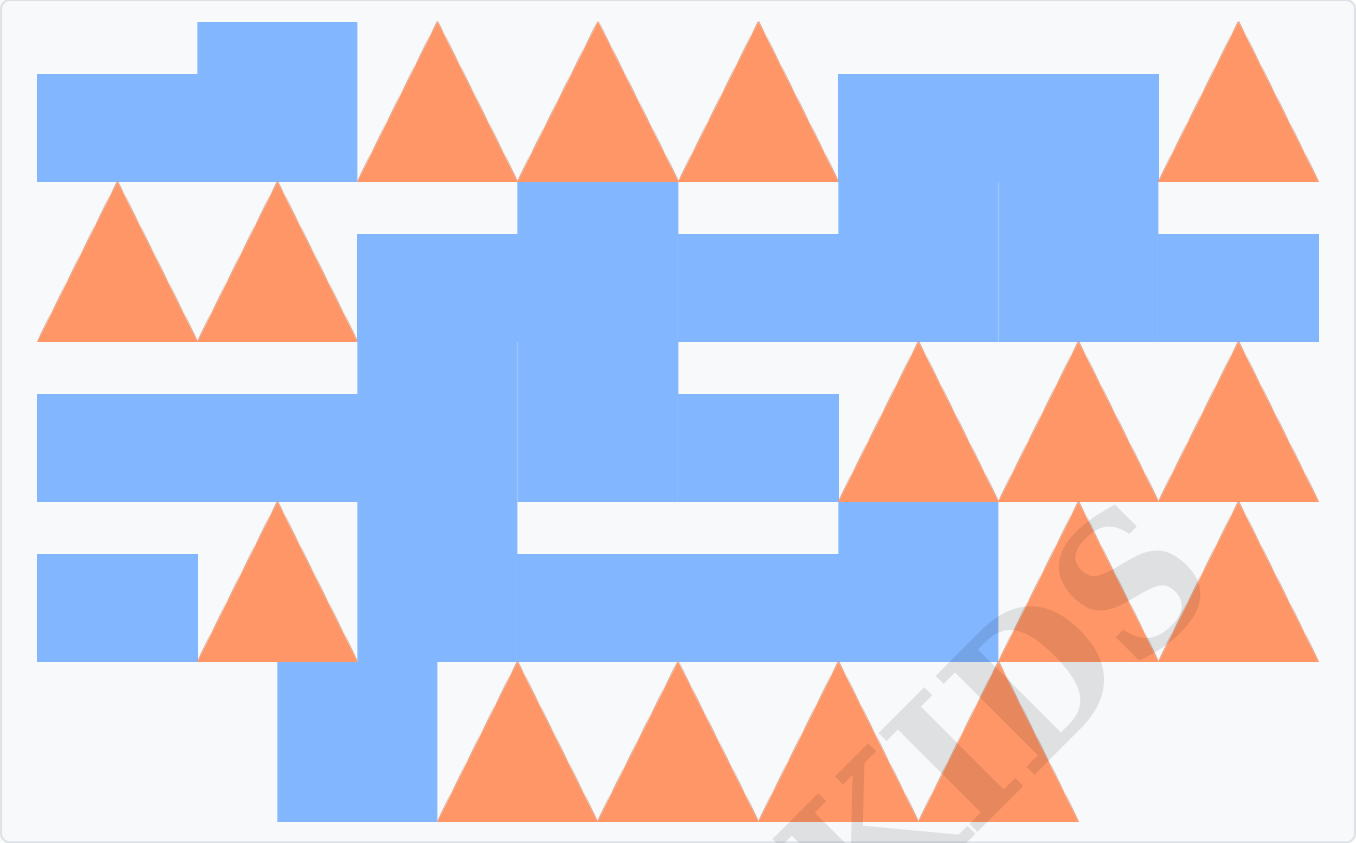

How many squares are there in the given image?

WONDERKIDS

A. 16
B. 1
C. 9
D. 11

Q9.

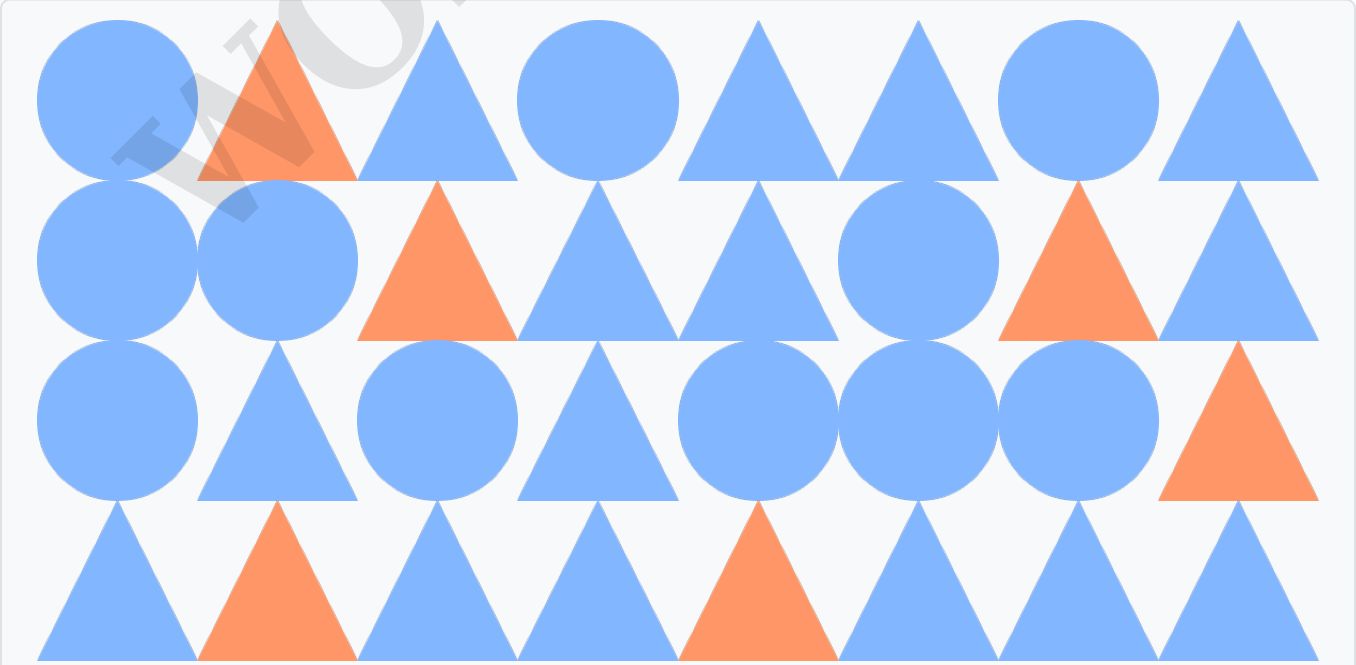

How many circles are there in the given image?

A. 11
B. 1

WONDERKIDS

C. 6

D. 14

## Q10.

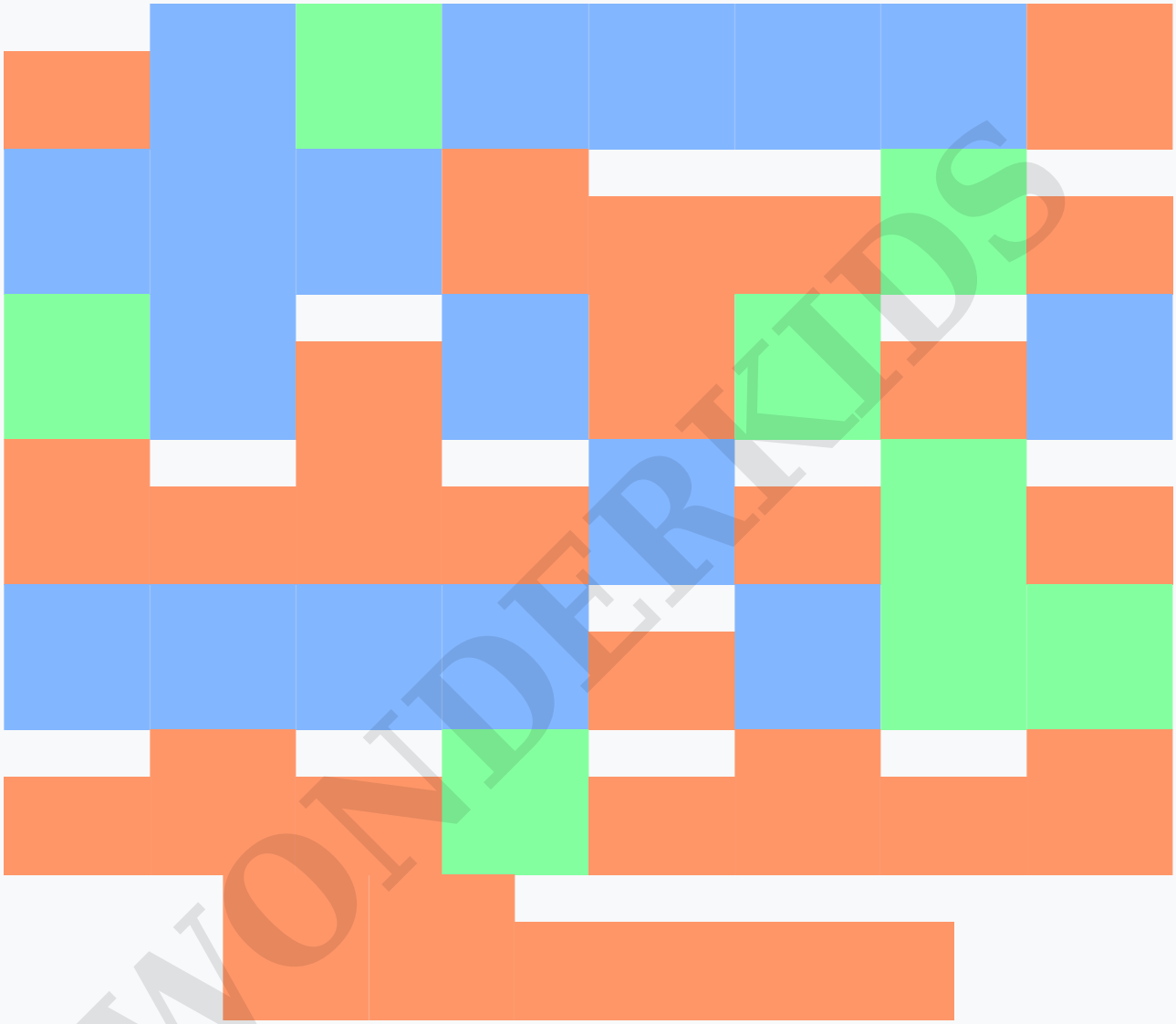

How many rectangles are there in the given image?

A. 10

B. 17

C. 8

D. 18

WONDERKIDS

# Answer Sheet

| | | |
|---|---|---|
| Q1. A | Q2. A | Q3. A |
| Q4. C | Q5. B | Q6. B |
| Q7. B | Q8. C | Q9. A |
| Q10. D | | |

WONDERKIDS